Year R Maths Home Learning ORANGE group – week beginning 18.1.21

Monday – Human Balance Scales

Collect a selection of different objects of different shapes and sizes from around the house. Become human balance scales by holding one object in each hand. Tip to show which item is heavier and which is lighter. Use the following vocabulary to talk about the mass of the objects.

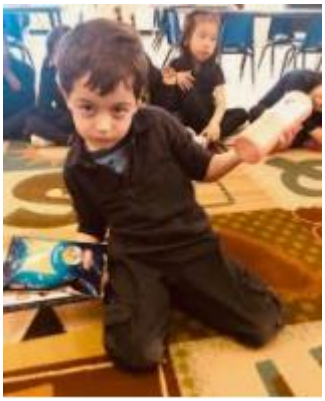

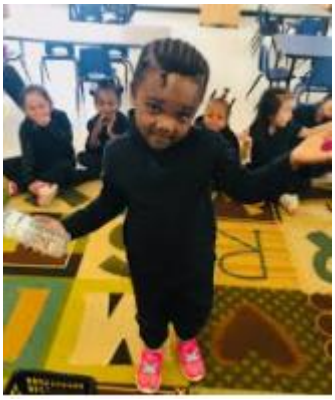

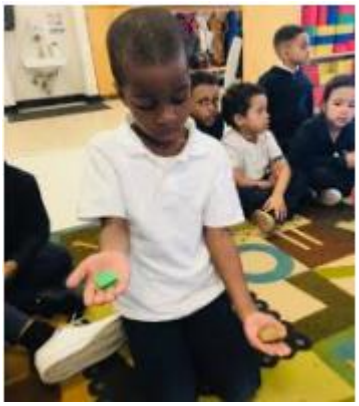

heavy	heavier	light	lighter

We would love to see some photos of you being a human balance scale!

Here are some videos online you might want to watch
https://www.youtube.com/watch?v=qUOQrXmfwDM

https://www.youtube.com/watch?v=1QUHONch0-4

Tuesday - We are learning to compare the mass of objects - Zoom at 10:30 with Miss Cooke

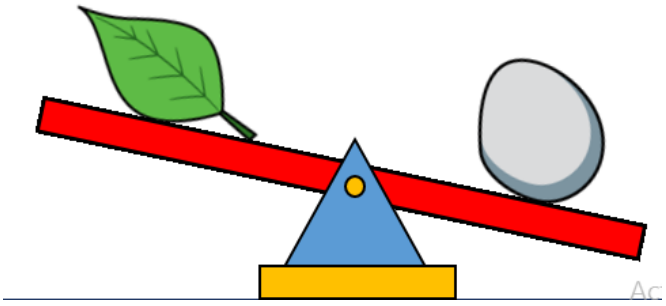

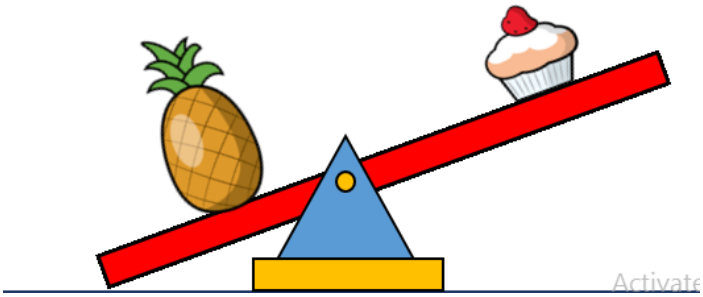

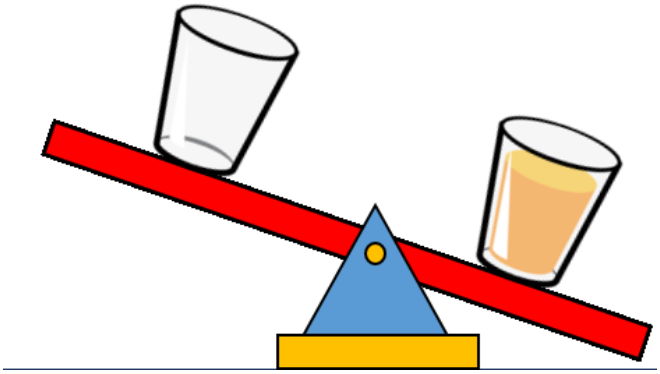

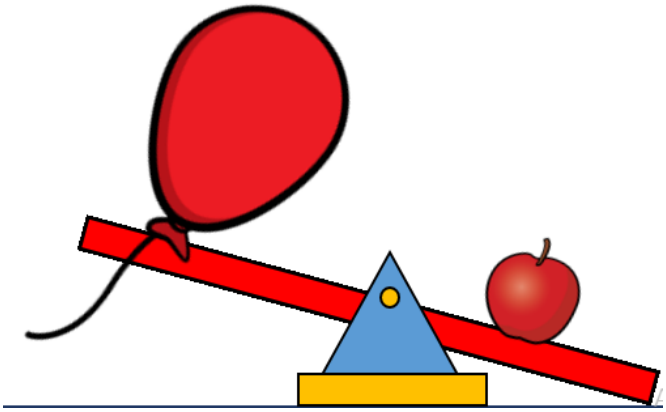

Choose the heaviest object on each set of scales:

Tick the heaviest object in each set:

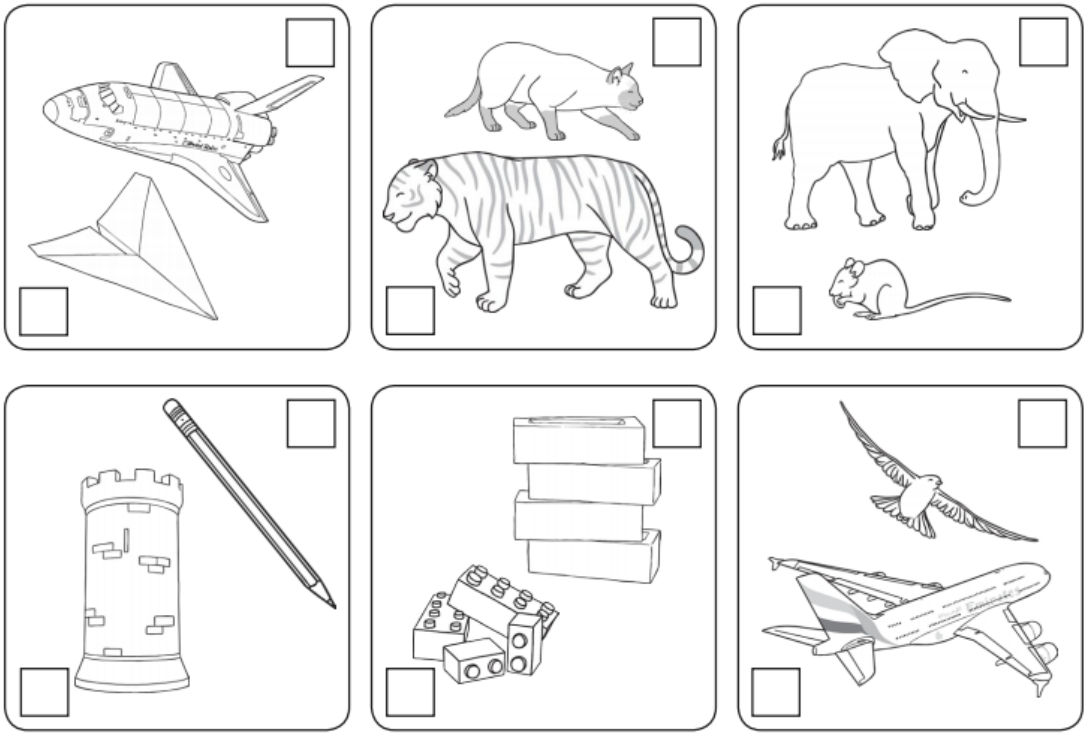

Wednesday – 'mini maths' – 2D shape revision

Watch the Numberblocks video here:

https://www.bbc.co.uk/iplayer/episode/b0bp2qlb/numberblocks-series-3-flatland

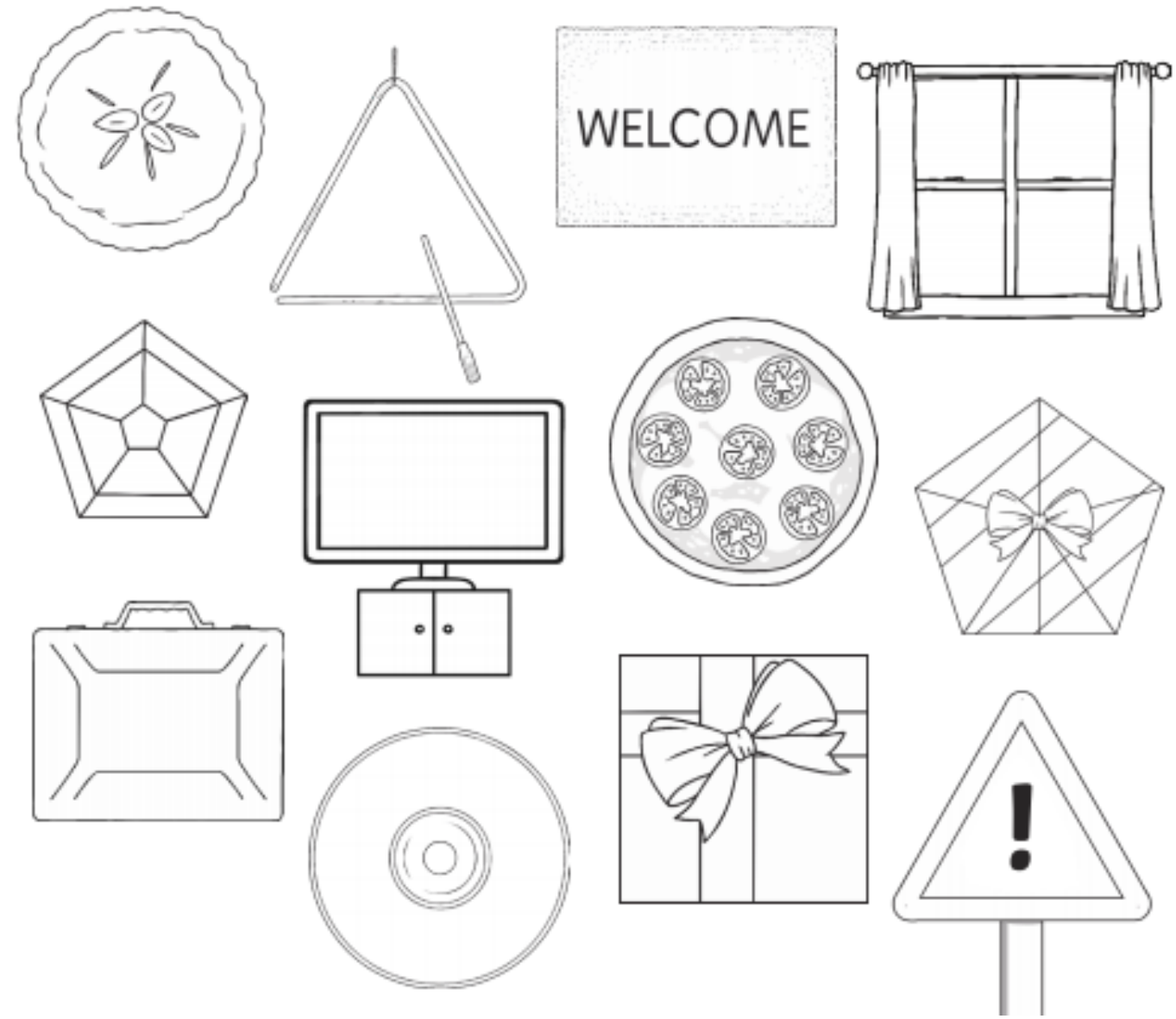

Colour the shapes to match the key.

circle	square	rectangle	triangle	pentagon
green	red	blue	yellow	orange

Thursday – comparing capacity of containers

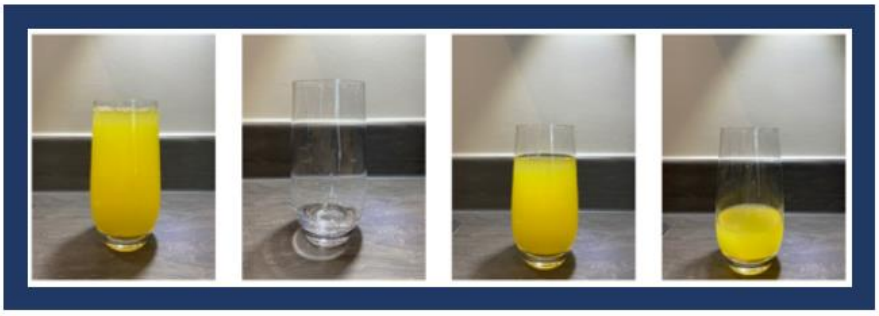

Fill cups with different amounts of liquid.

What do you notice?

Use the key vocabulary to talk about and compare each cup.

Key vocabulary
full
empty
nearly full
nearly empty

What happens if you change the size of your cup.

What do you notice when you use a tall, thin cup or a short, wide cup?

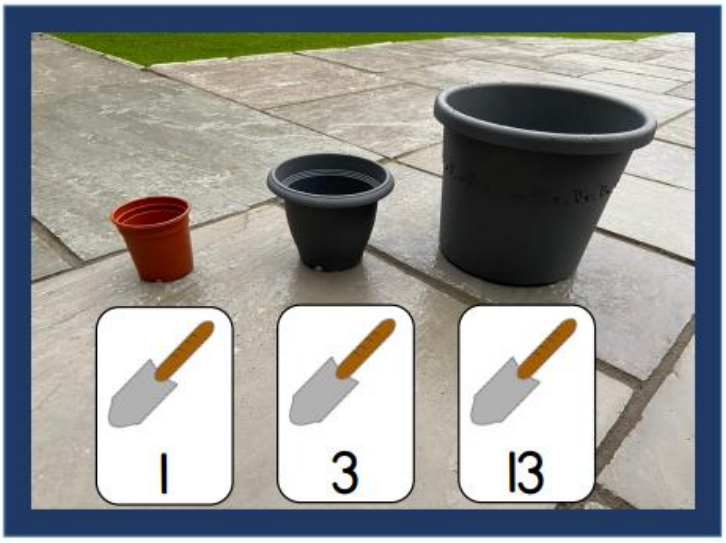

Explore filling different sized containers.

What do you notice?

Which pot holds the most? Which pot holds the least?

Key vocabulary	
smaller	smallest
larger	largest
most	least

Friday – We are learning to compare the capacity of containers - Pre-recorded session –l ink to be sent out to you

Circle the container which holds LESS

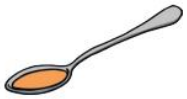

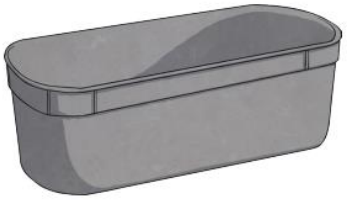

Circle the container which holds MORE

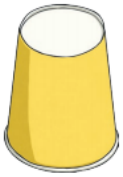

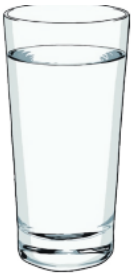

Circle the container which holds the MOST

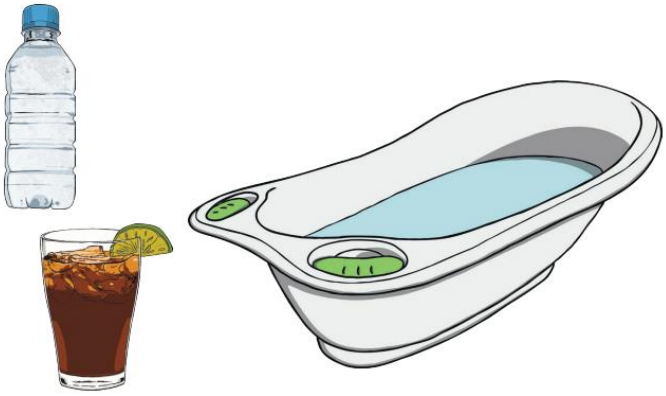

Circle the container which holds the LEAST

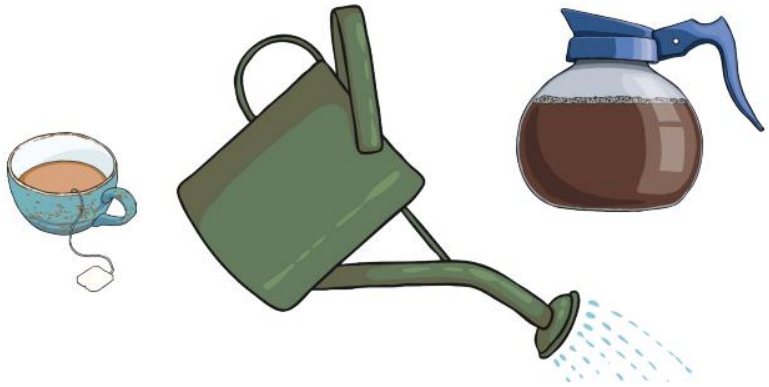

How many cups of water does it hold?

Object	Number of cups of water
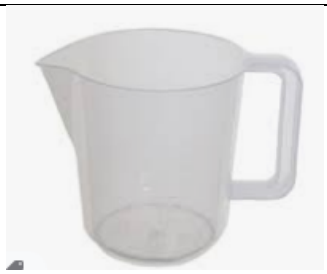	
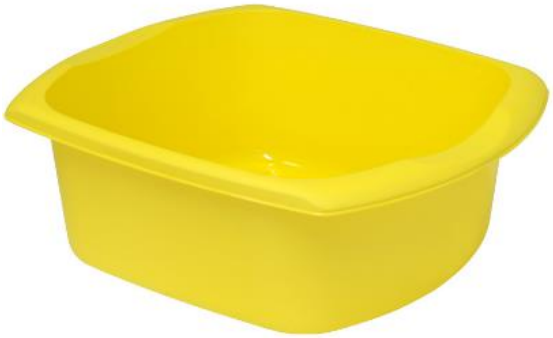	
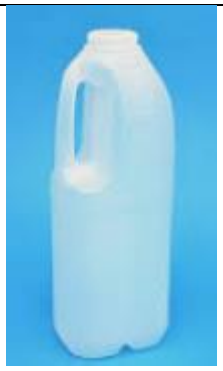	
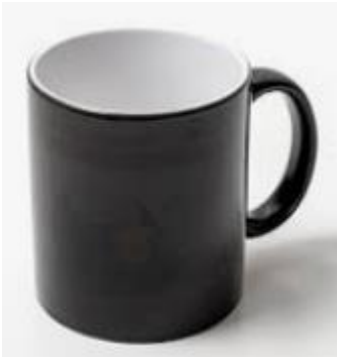	

Which held the most? _____

Which held the least? _____