5/10/23

Use your knowledge to identify the missing numbers on the number line sections.

Remember, you don't need to print this out, you can just write a list of the missing numbers on a piece of paper. 😊

1.	1 2 4 6 7 10
2.	91 93 95 96 97 100
3.	22 25 26 28 29
4.	72 73 75 76 80
5.	41 44 45 46 49
6.	33 34 37 39
7.	62 64 68
8.	11 13 15 18 19 20

Challenge – Can you create a number line for the next set of numbers after 100?